The Dots-and-Boxes Game

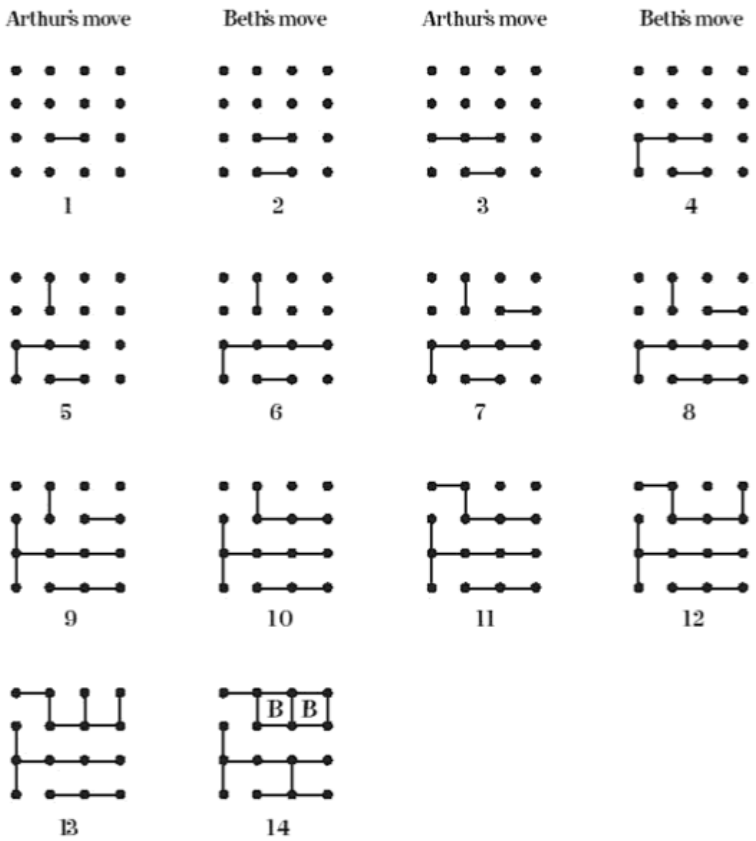

The Dots-and-Boxes Game

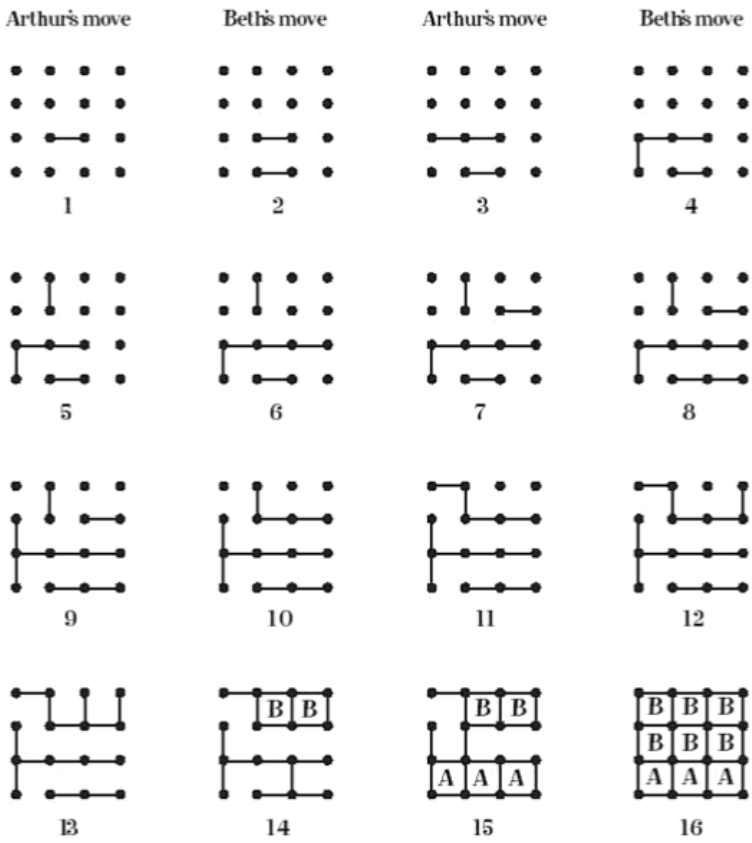

Figure 1. Arthur's and Beth's game.

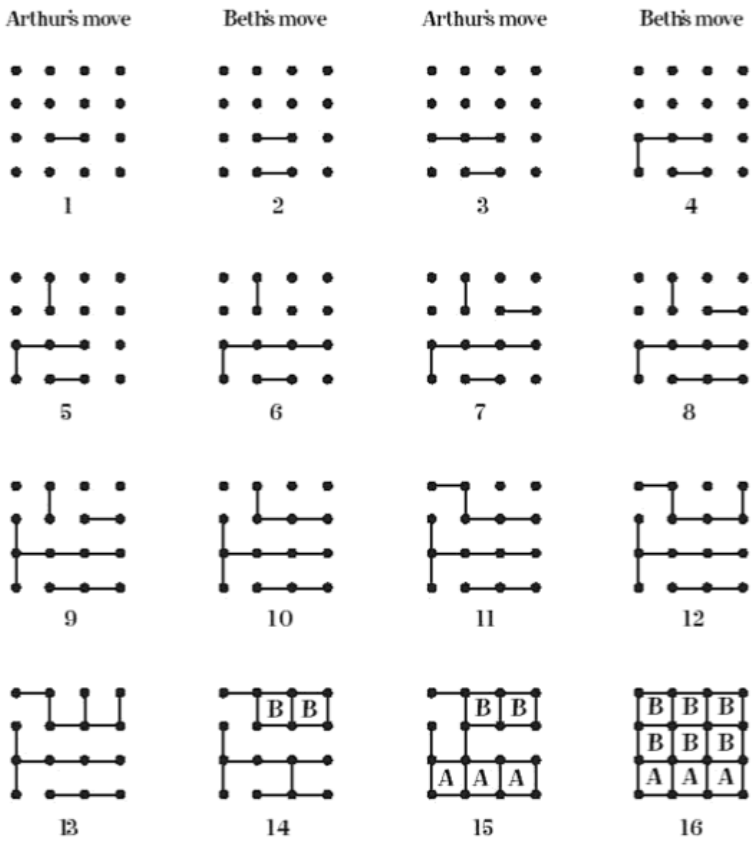

Figure 1. Arthur's and Beth's game.

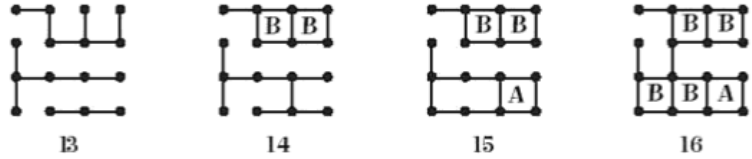

Figure 2. Amy's brilliance astounds Babar.

"In Dots-and-Boxes [...] every advance can be associated with a new mathematical insight! Players on each plateau all share some key insight which remains unknown to those on lower levels.

[...] Dots-and-Boxes is the mathematically richest popular child's game in the world, by a substantial margin."

— Elwyn Berlekamp, Preface ***The Dots and Boxes Game: Sophisticated Child's Play***

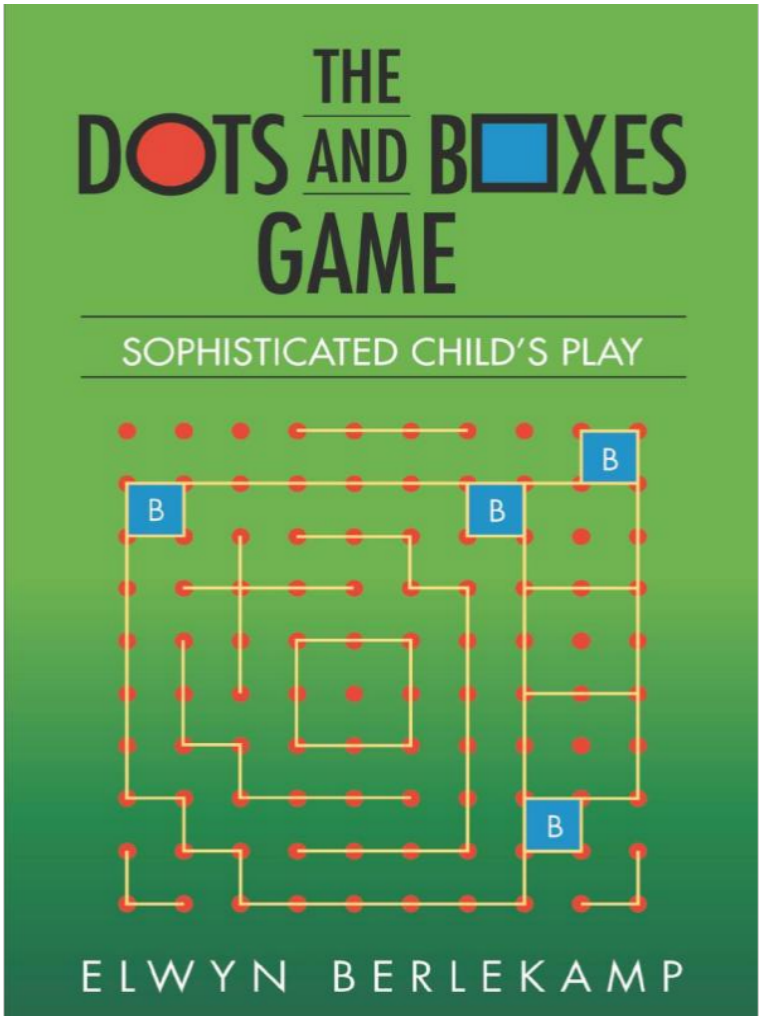